קווים במעגל

כמה קווים נדרשים כדי למתוח קווים בין כל שתי נקודות על היקף המעגל?

א. 2 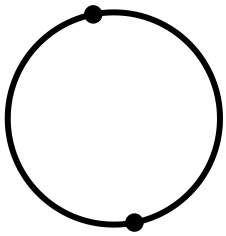	ב. 3 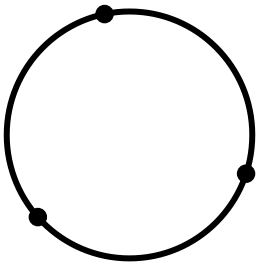
ג. 4 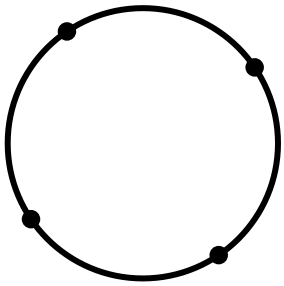	ד. 5 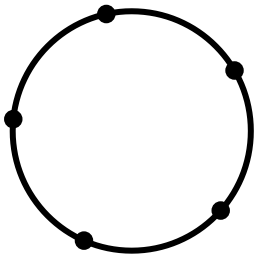
ה. 6 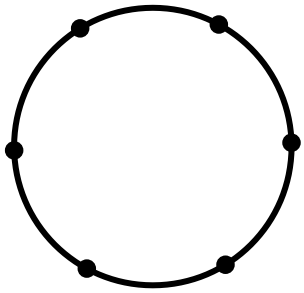	ו. 8 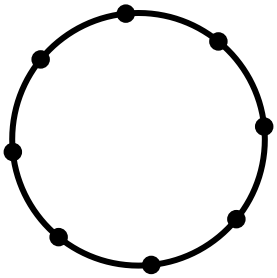
ז. 10 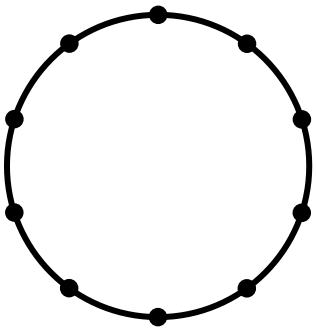	ח. 12 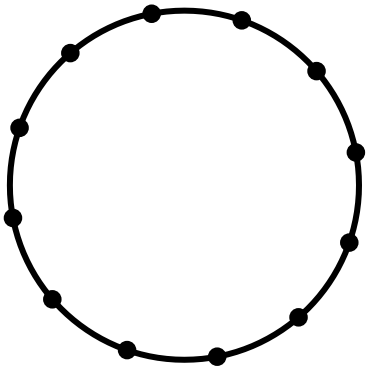